(C) 2013 PrimaryClass.co.uk

How can we work out the missing numbers?

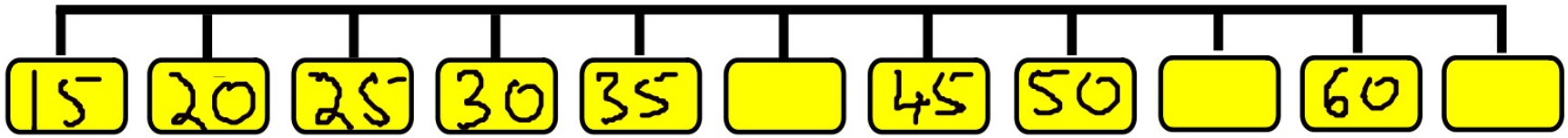

What is the rule?

Is it + or -?

(C) 2013 PrimaryClass.co.uk

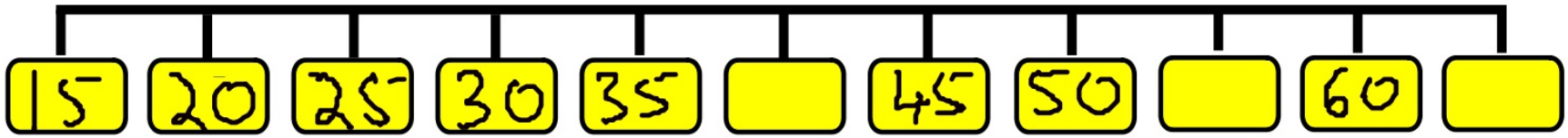

How can we work out the missing numbers?

How can we tell if we make a mistake?

(C) 2013 PrimaryClass.co.uk

How can we work out the missing numbers?

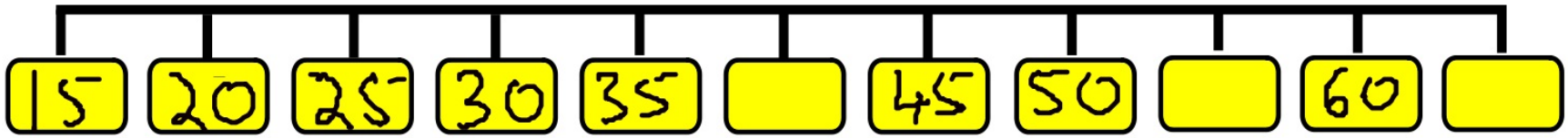

(C) 2013 PrimaryClass.co.uk

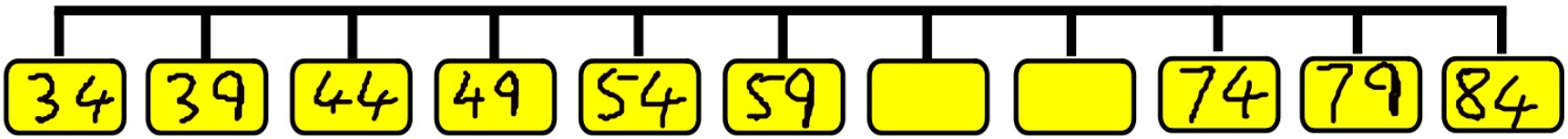

What about this one?

Can you see a pattern in the units?

What is the rule?

Is it + or -?

(C) 2013 PrimaryClass.co.uk

Why is this one harder?

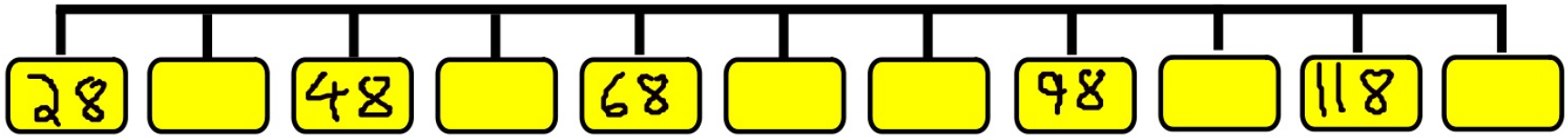

(C) 2013 PrimaryClass.co.uk

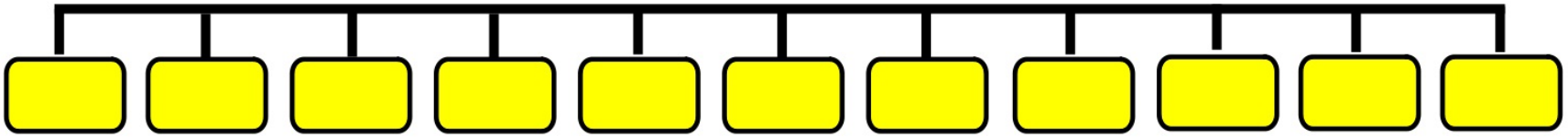

Lets make a sequence with these numbers. 16 18

Shall we do a + or -?

What will the steps be?

(C) 2013 PrimaryClass.co.uk

Lets make a sequence with these numbers. 38 33

Shall we do a + or -?

What will the steps be?

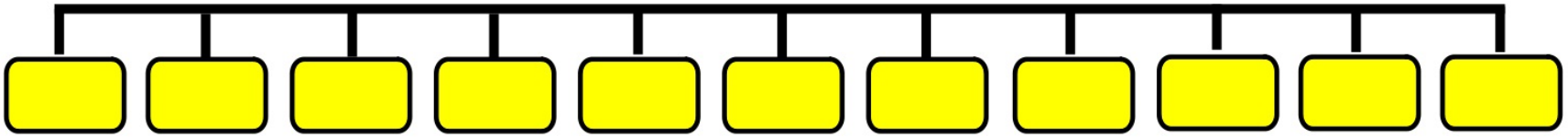

(C) 2013 PrimaryClass.co.uk

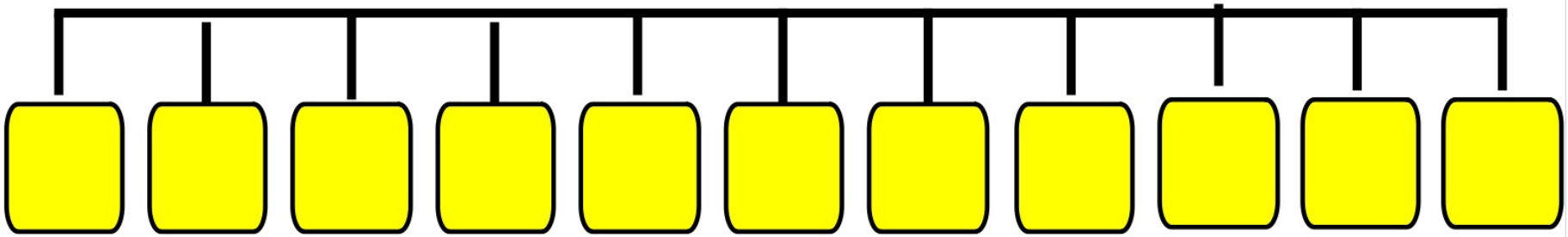

(C) 2013 PrimaryClass.co.uk

Make number sequences using these grids.

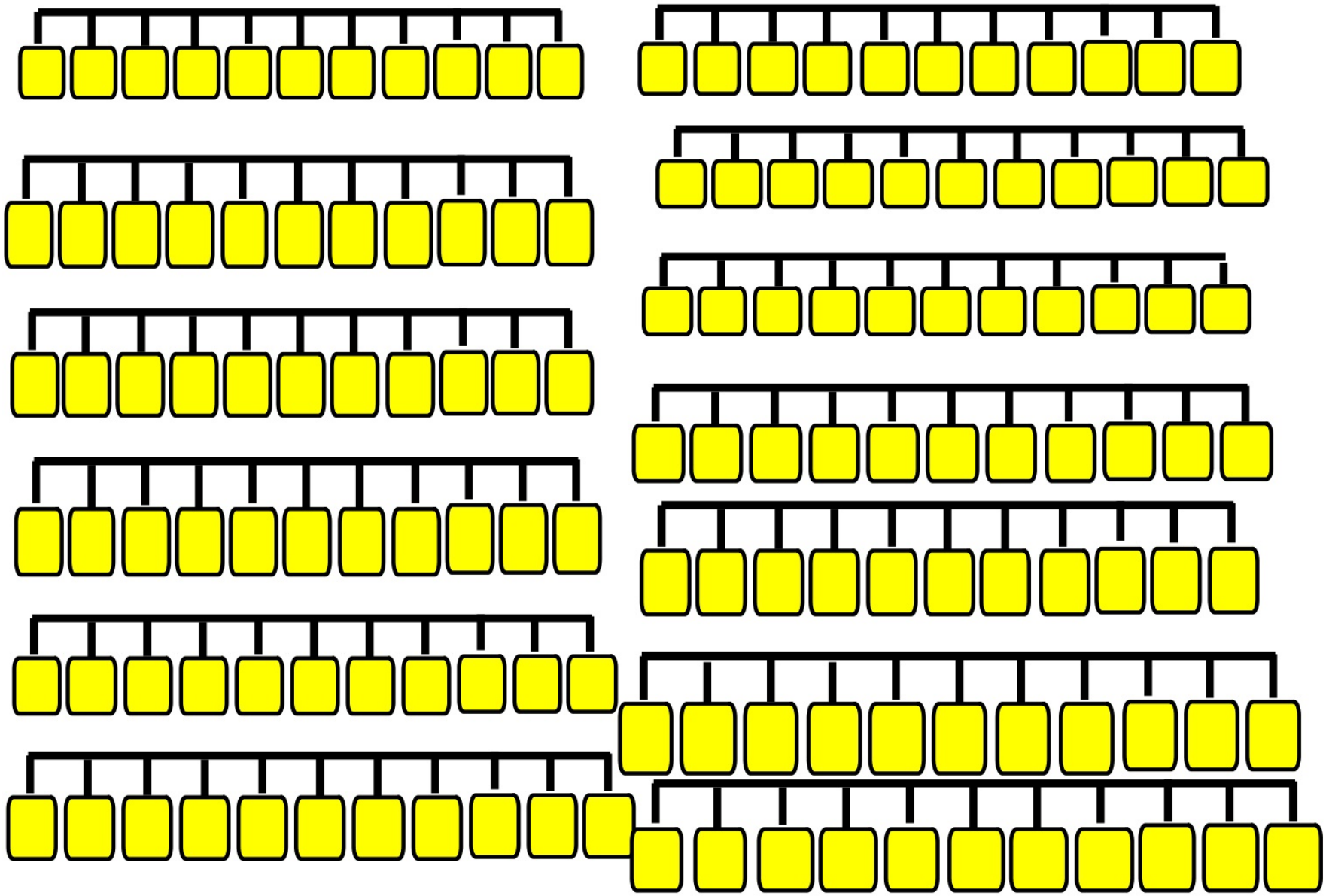

(C) 2013 PrimaryClass.co.uk

To create number sequences

On your whiteboard, make a number sequence for your partner to solve.

Think of the rule first!

Is it + or -?

Use steps of 2, 3, 4, 5 and 10.

Can you make one where there are no numbers next to each other?